Practice Exercises

Name:_____ Date:_____

"A Visit to the Doctor is Good"

Maria is counting using her dinosaur stickers and x-rays to represent tens and ones.
Using the key below, add up the total number and write it on the line in each box.
Then determine which side is greater using the symbols > and <.

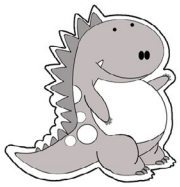
=10

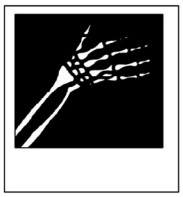
=1

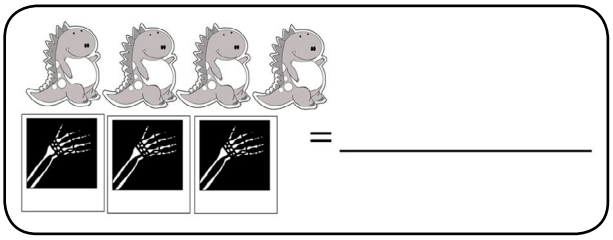
= _____

_____

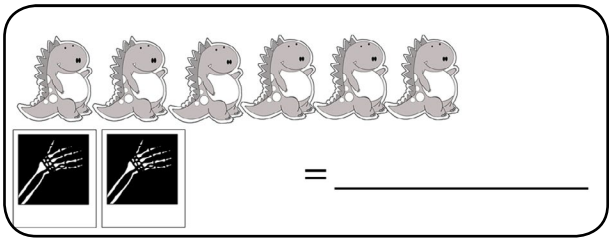
= _____

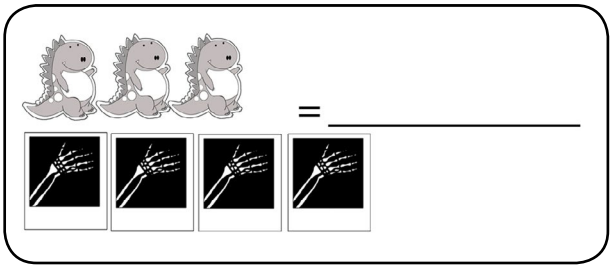
= _____

_____

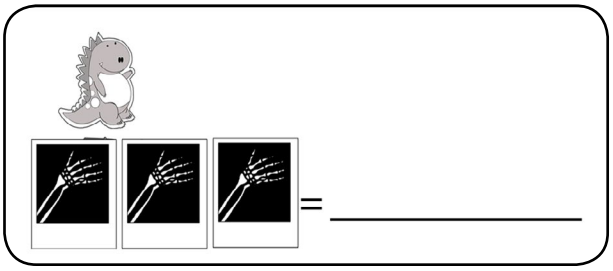
= _____

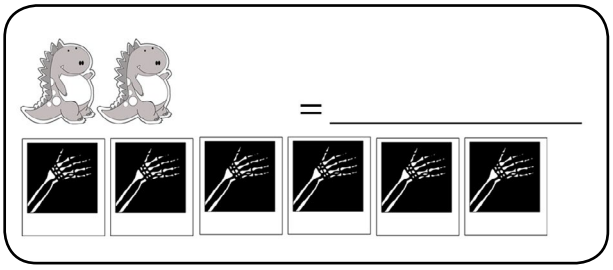
= _____

_____

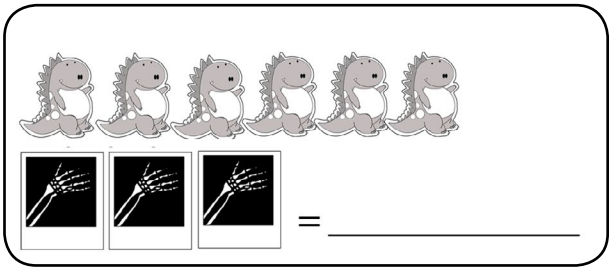
= _____